Garden Bird Graph

Use the completed graph to answer the questions.

Garden Bird	Tally
Robin	||||
Chaffinch	~~||||~~
Magpie	|||
Blue tit	||
Pigeon	|

5					
4					
3					
2					
1					
	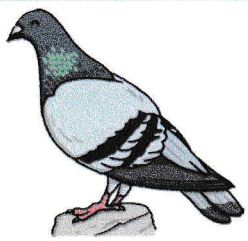	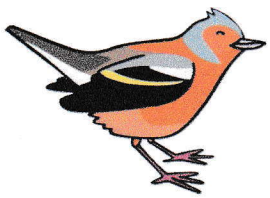	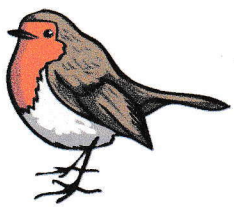	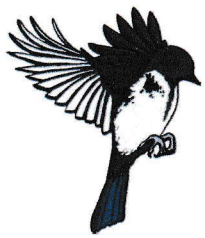	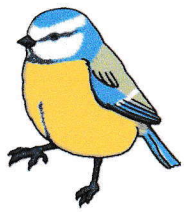

visit twinkl.com

Questions

1.

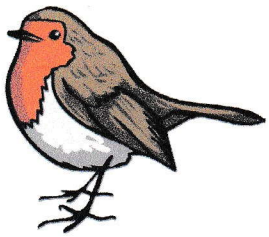

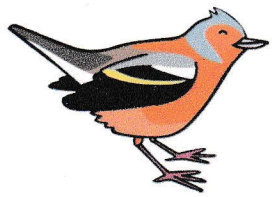

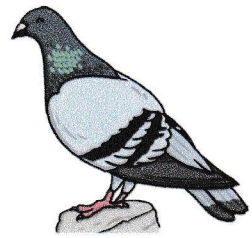

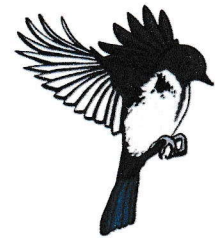

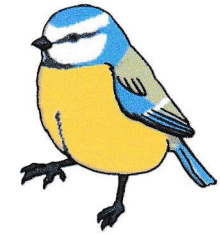

How many of each garden bird were seen?

_____ _____ _____ _____ _____

2. How many were seen altogether? _____

3. Which garden bird was seen the most? _____

4. Which garden bird was seen the least? _____

5. How many more robins than pigeons were seen? _____

6. How many fewer blue tits than robins were seen? _____

7. Which garden bird was seen only once? _____

8. 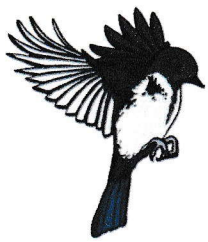 + 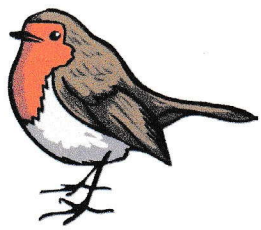 = _____

9. 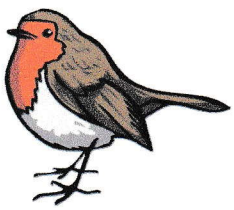 + 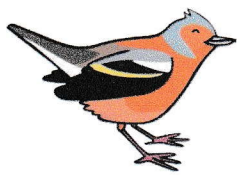 = _____

visit twinkl.com